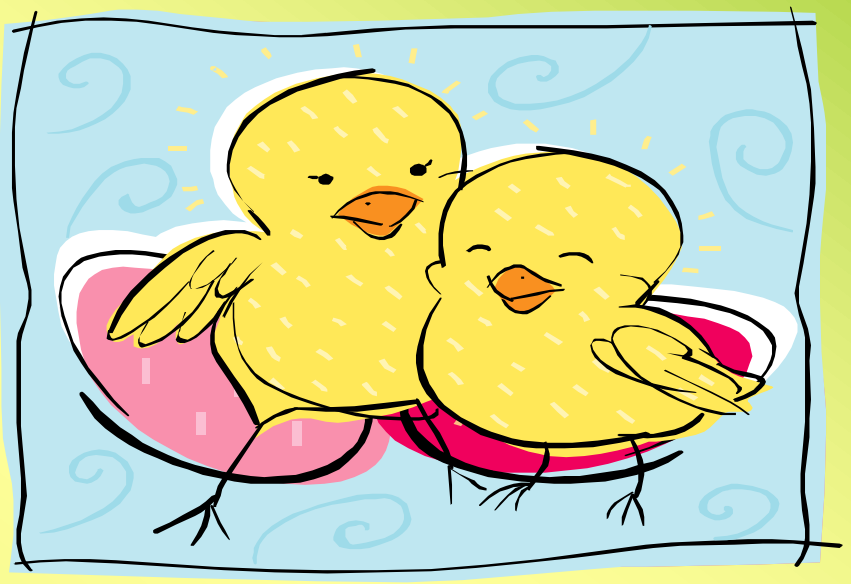

Dalyba į 2 lygias dalis

Parengė specialioji pedagogė metodininkė Liuda Bartkuvienė

Užrašykite dalybos veiksmą.

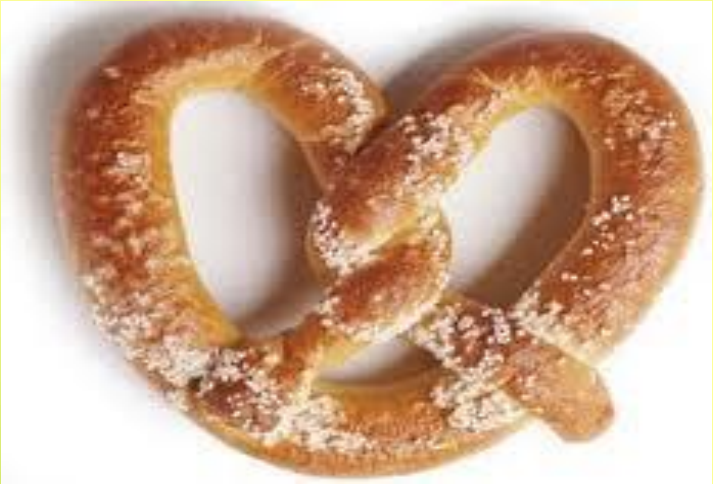

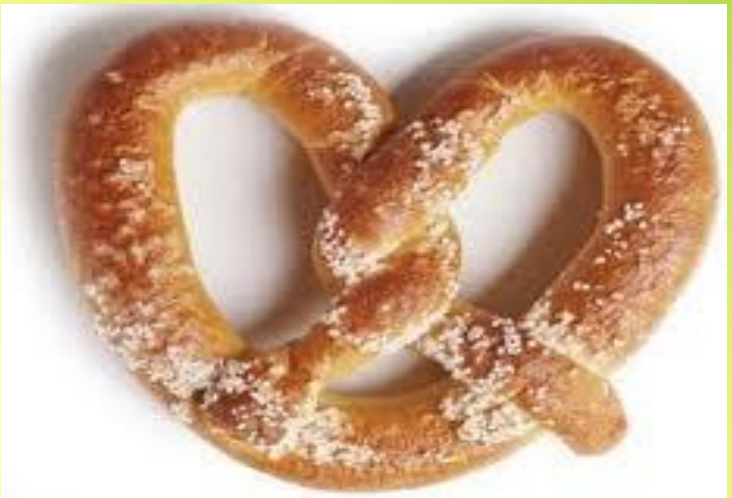

	:		=	

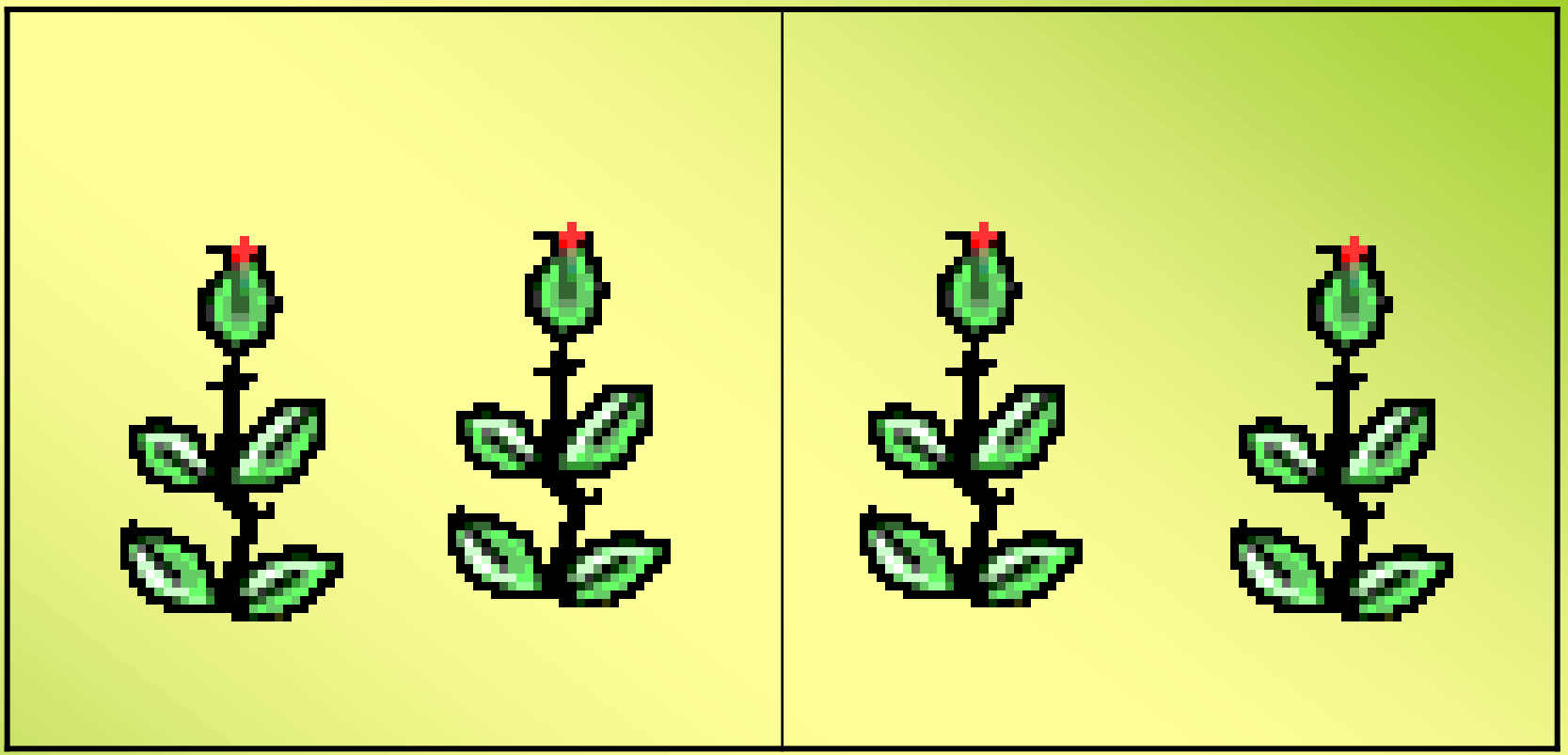

	:		=	

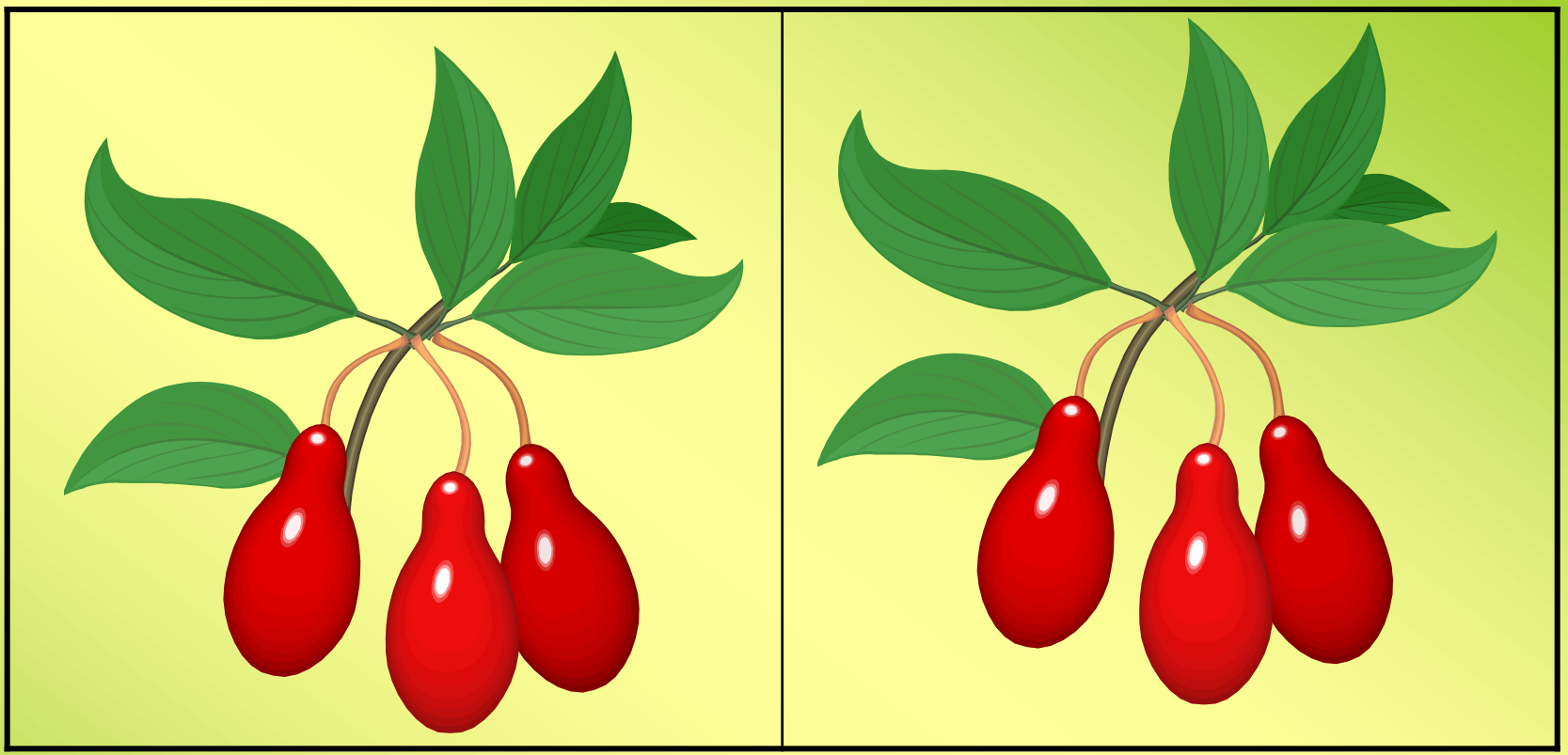

	:		=	

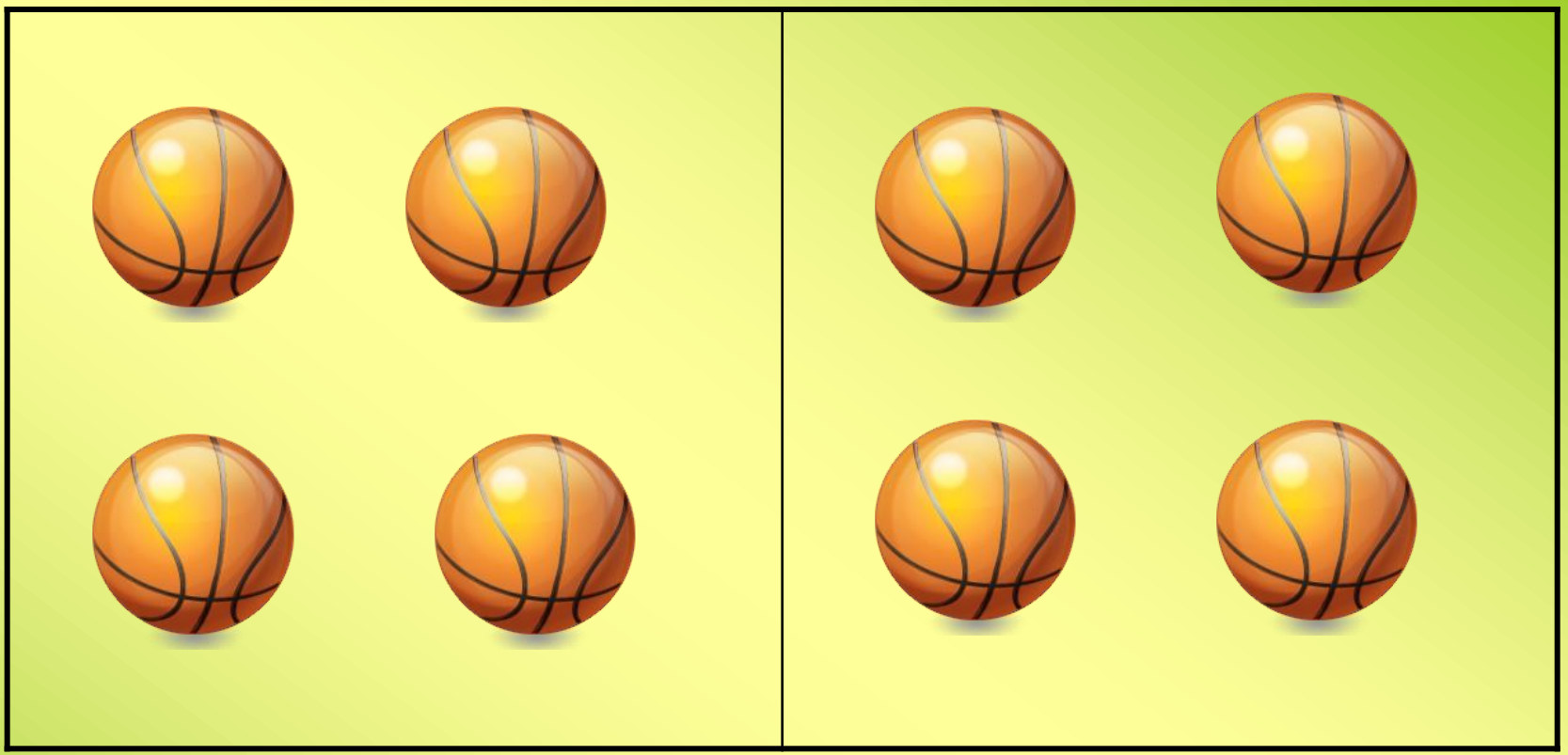

	:		=	

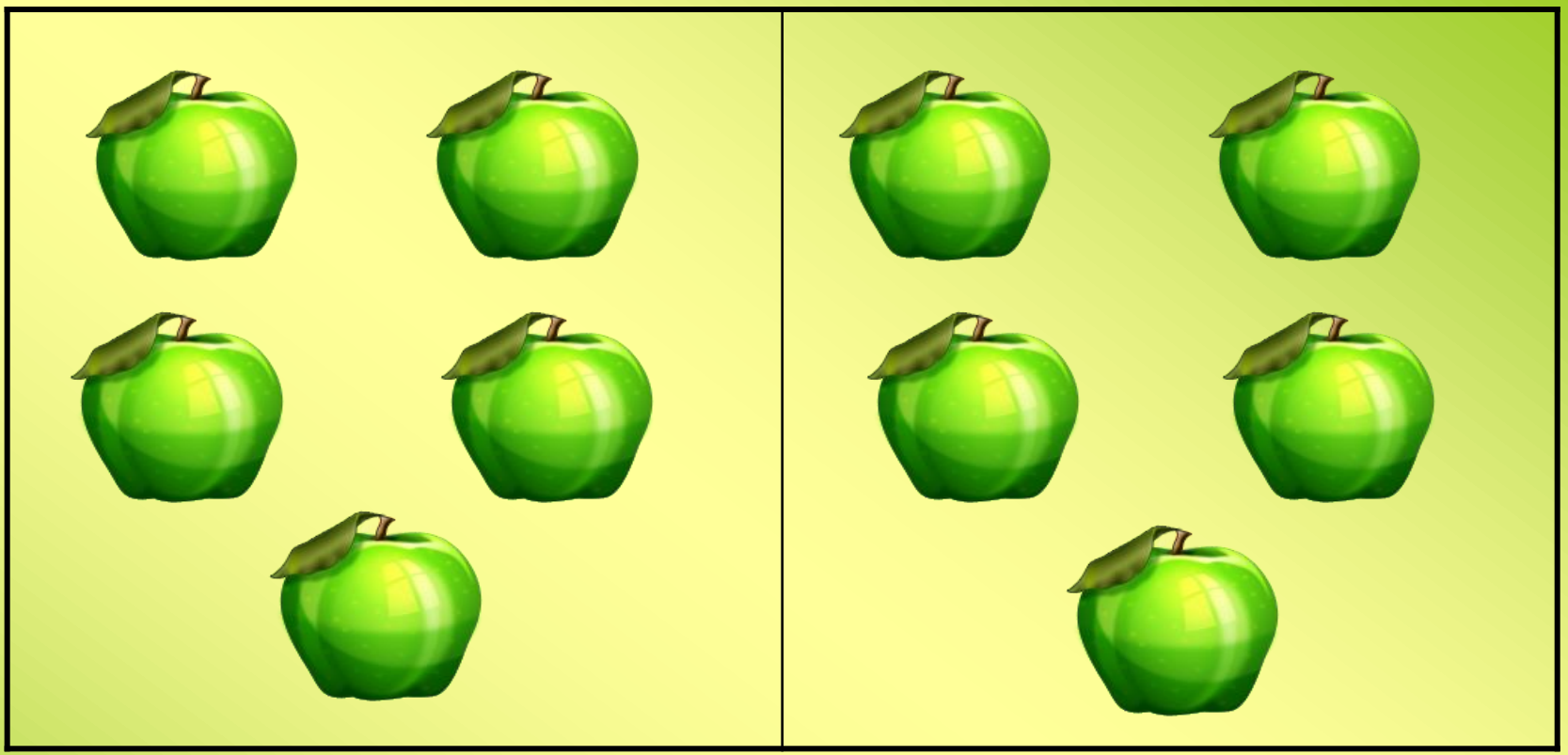

	:		=	

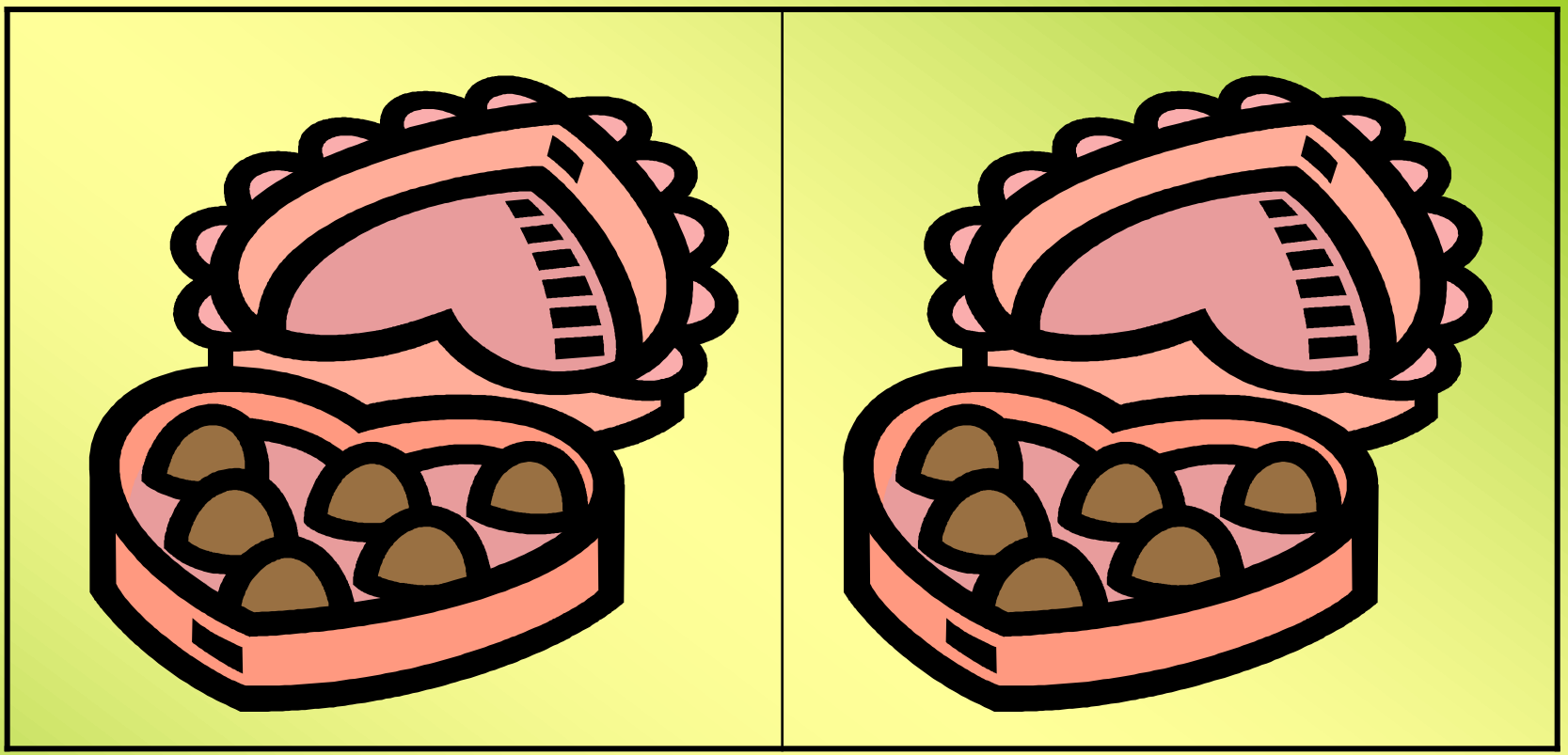

	:		=	

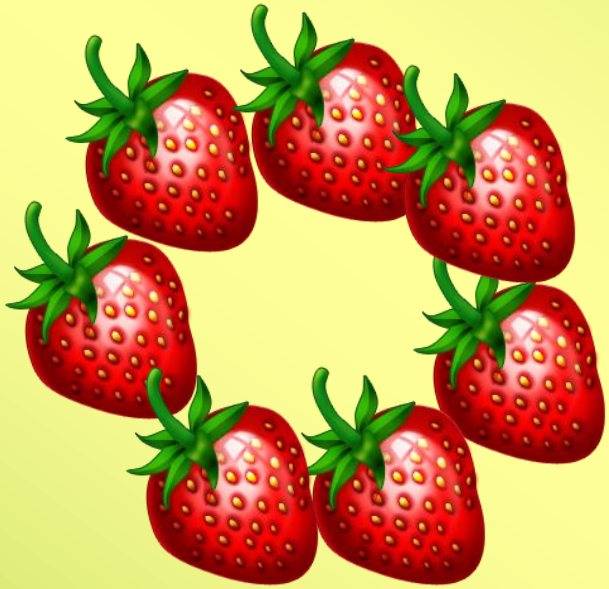

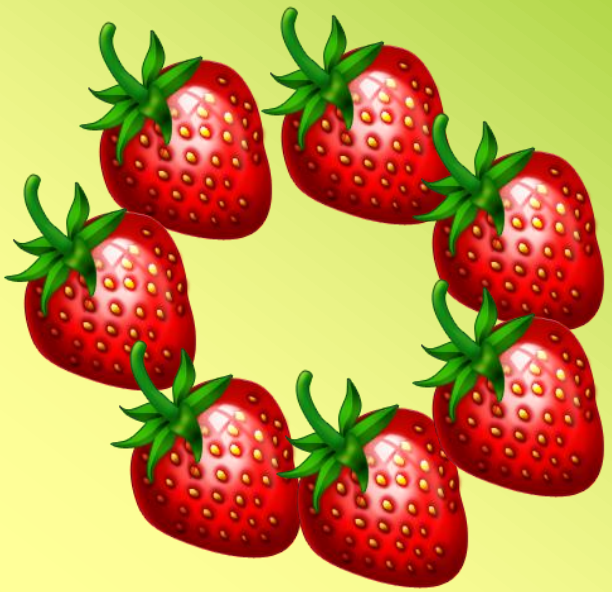

	:		=	

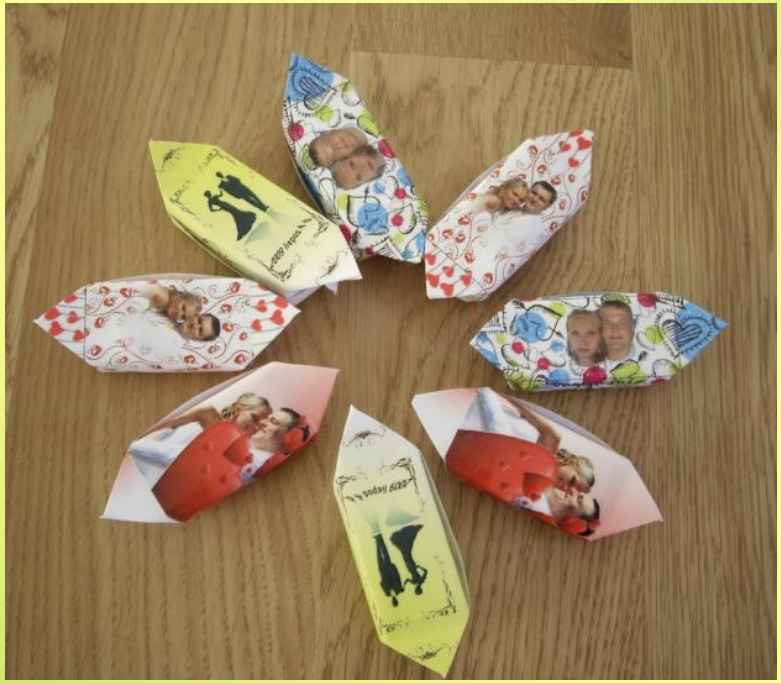

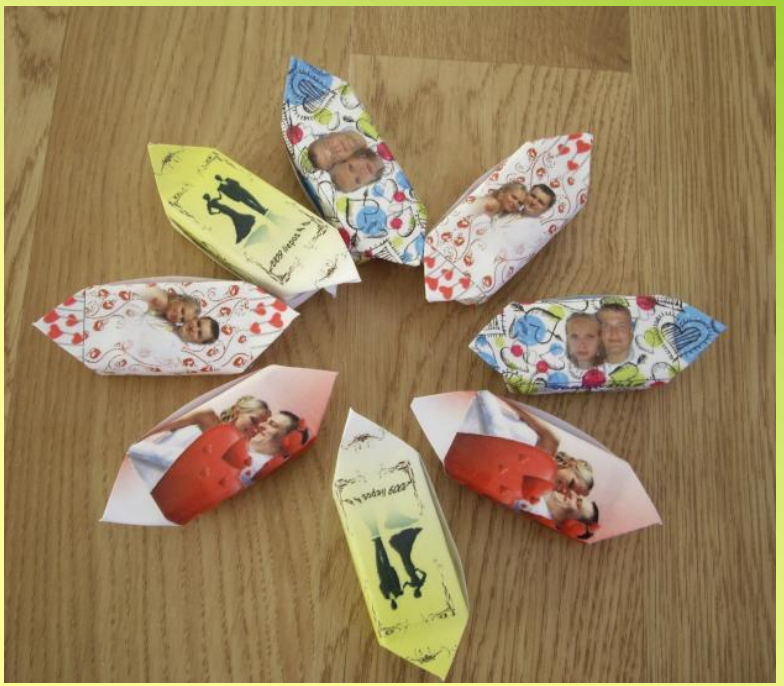

	:		=	

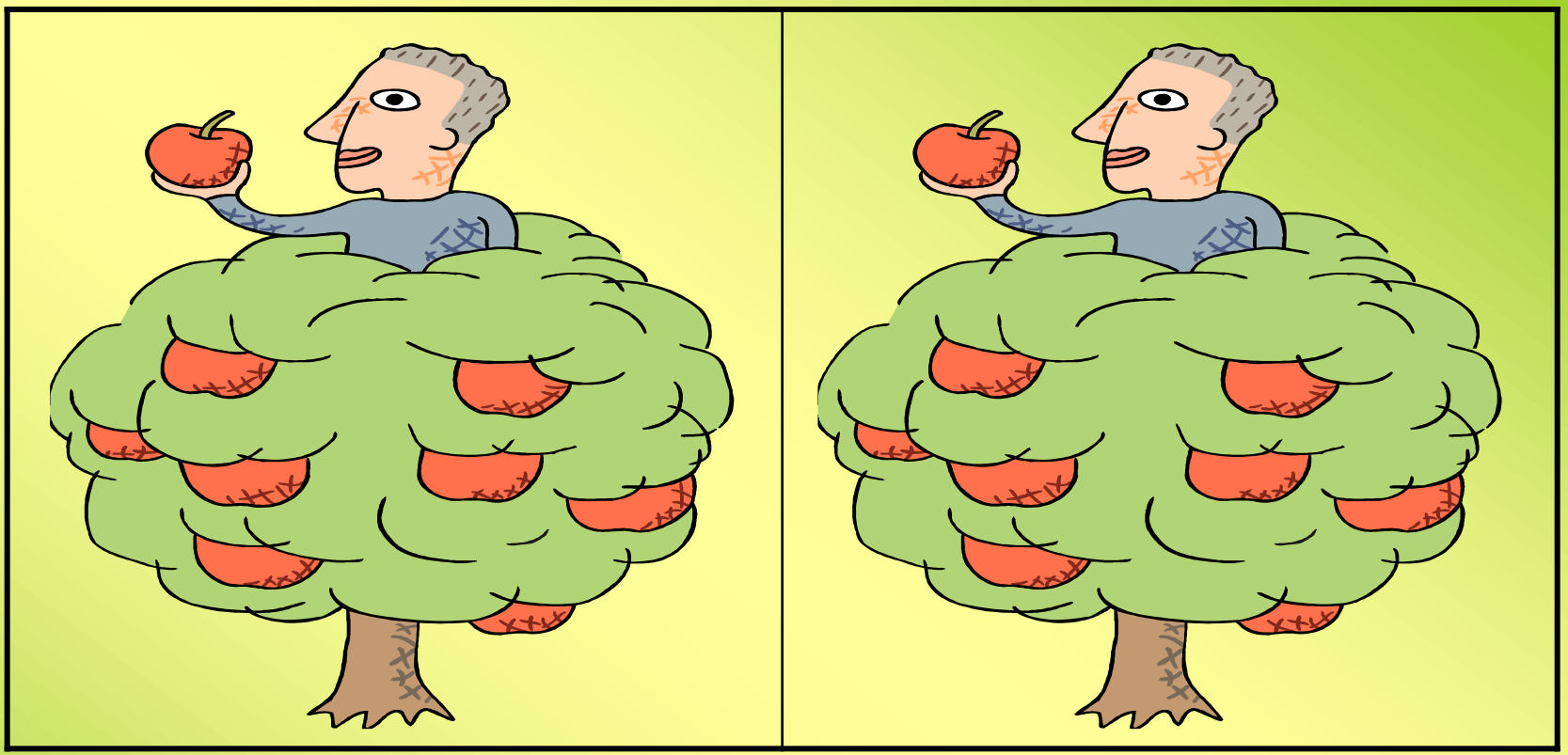

	:		=	

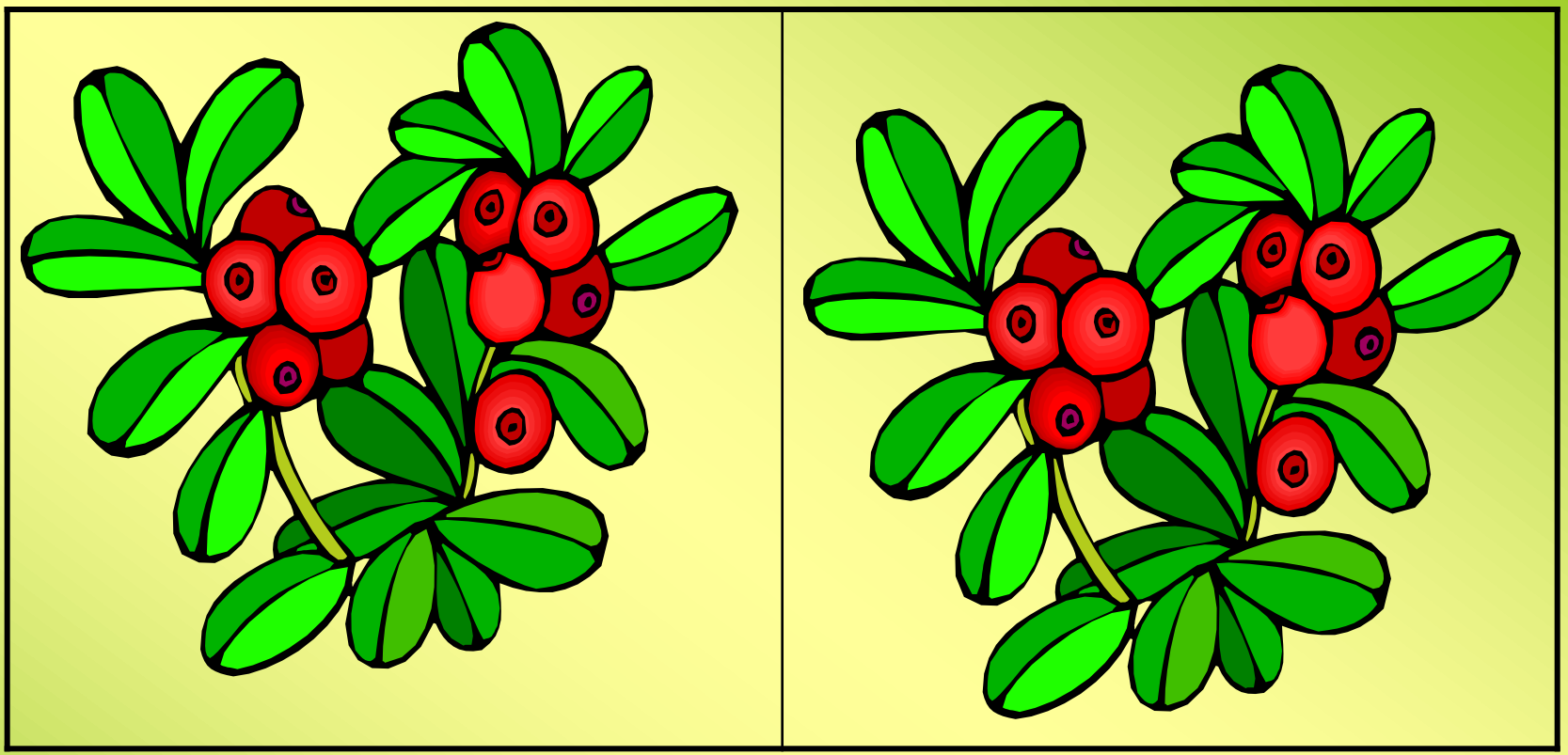

	:		=	

Įsidėmėkite!

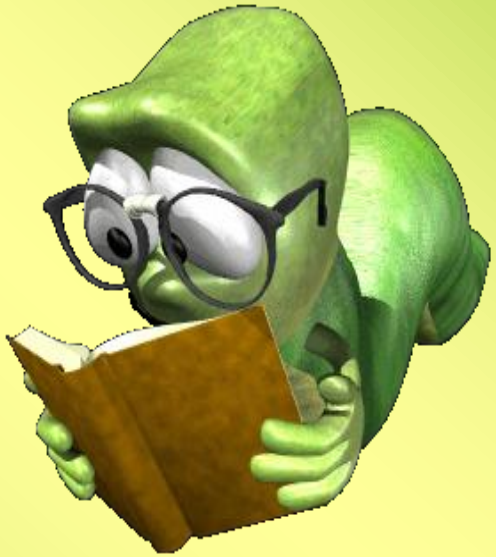

2 : 2 = 1
4 : 2 = 2
6 : 2 = 3
8 : 2 = 4
10 : 2 = 5
12 : 2 = 6
14 : 2 = 7
16 : 2 = 8
18 : 2 = 9
20 : 2 = 10